Graphs

Show the graph that represents the picture

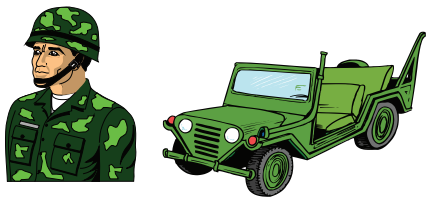

A

	X	X
	X	X

B

	X
	X

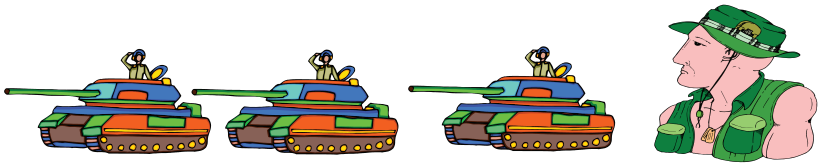

A

	X	X	X
	X		

B

	X	X	
	X	X	X

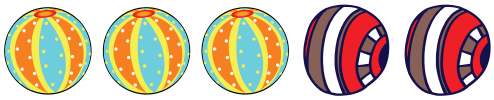

A

	X	X	
	X	X	X

B

	X	X	X
	X	X	X

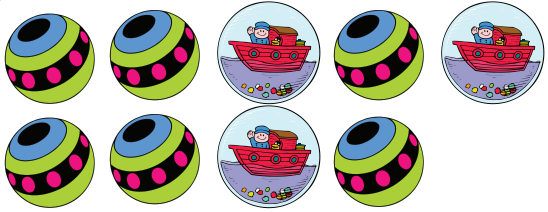

A

	X	X	X	X	X	X
	X	X	X			

B

	X	X	X	X	X	X
	X	X				

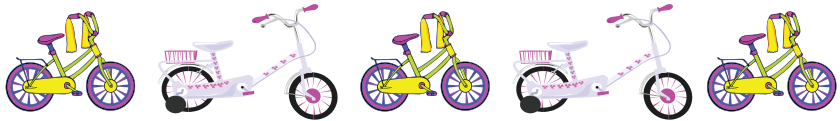

A

	X	X	X
	X	X	

B

	X	X	
	X	X	X

www.kizmath.com